Measure the radius and find the circumference of each given circle. Round your answer to the nearest tenth.

1)

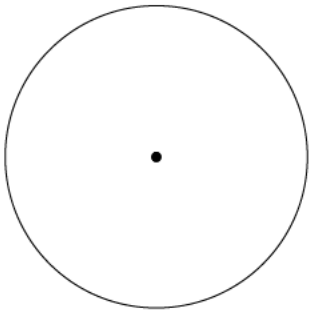

2)

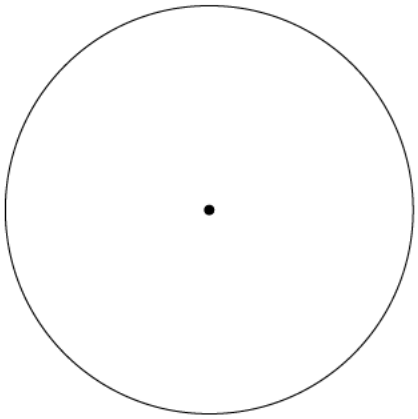

3)

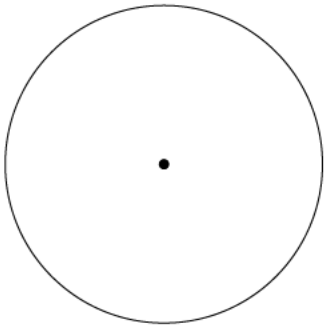

4)

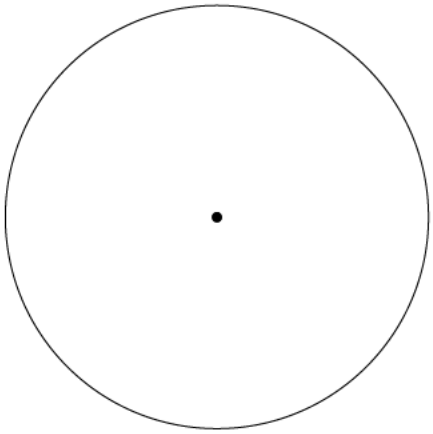

You may use this math worksheet as long as you help someone learn math. -> MATHX.NET <-

5)

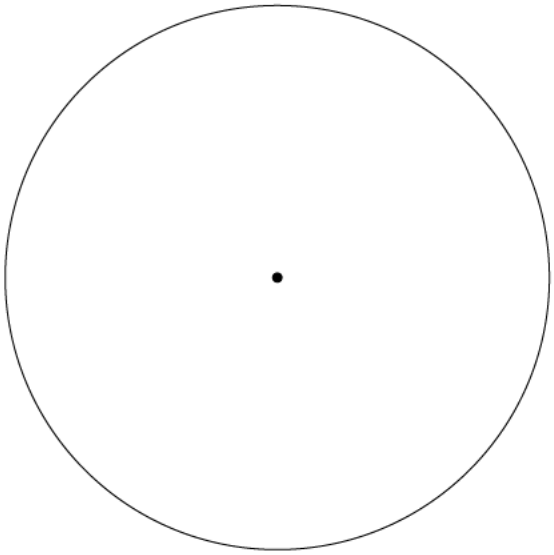

6)

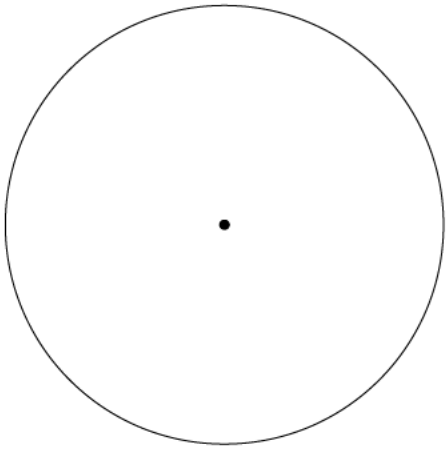

7)

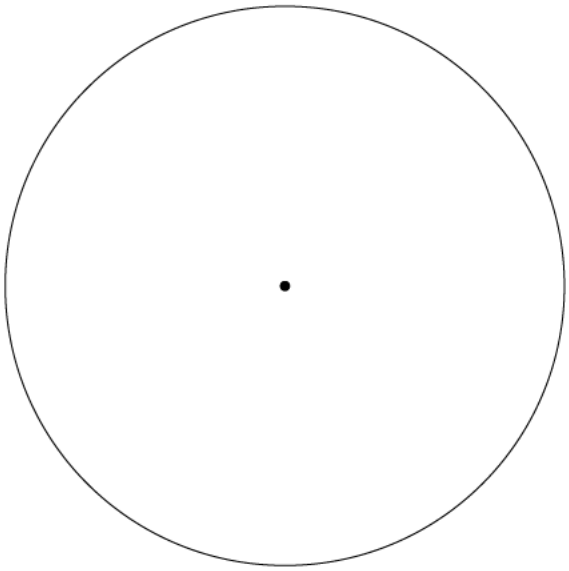

8)

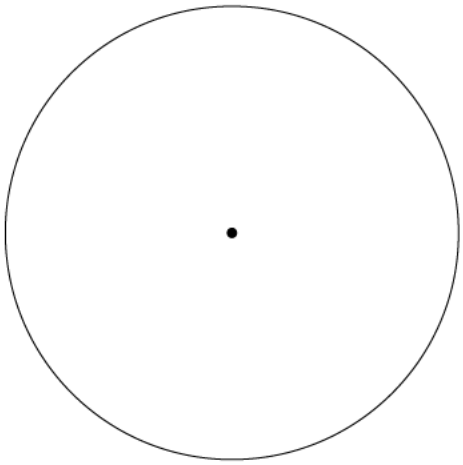

You may use this math worksheet as long as you help someone learn math. -> MATHX.NET <-

9)

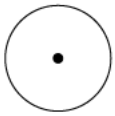

10)

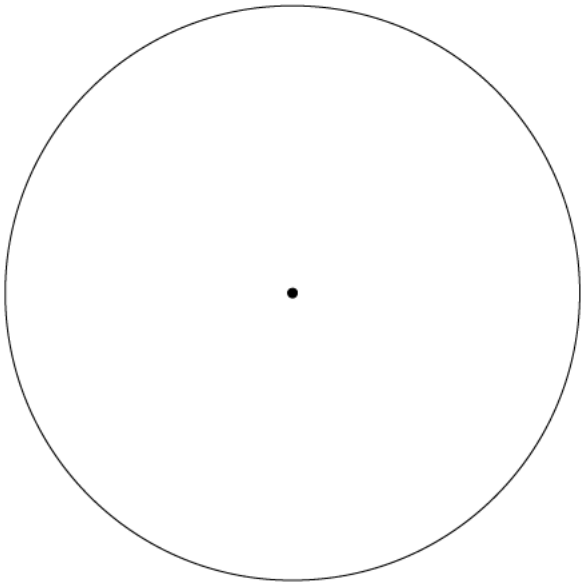

11)

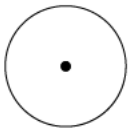

You may use this math worksheet as long as you help someone learn math. -> MATHX.NET <-

12)

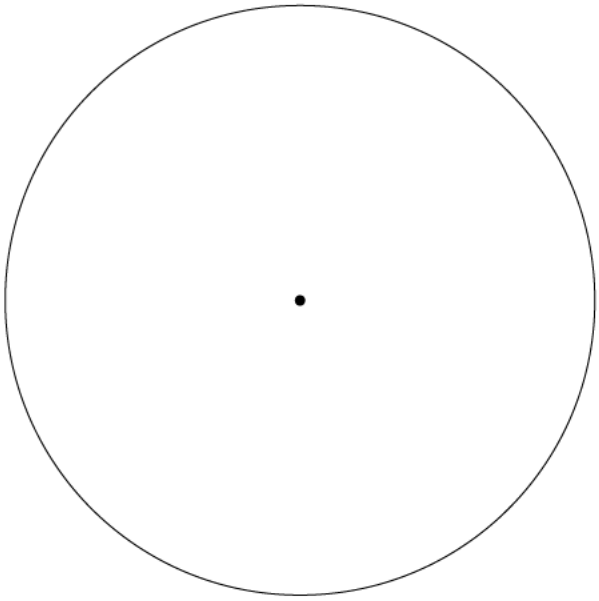

13)

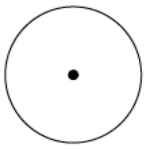

14)

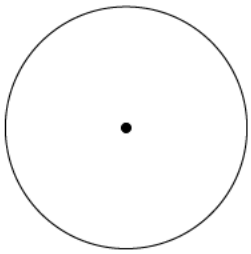

You may use this math worksheet as long as you help someone learn math. -> MATHX.NET <-

15)

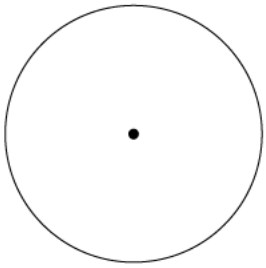

16)

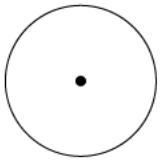

17)

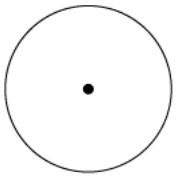

18)

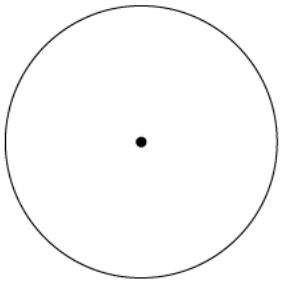

19)

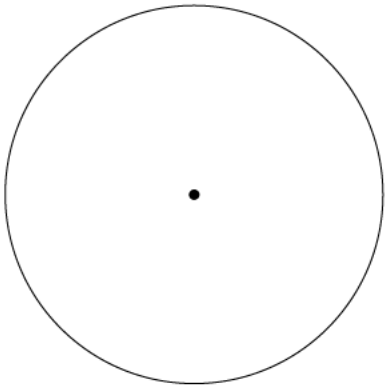

20)

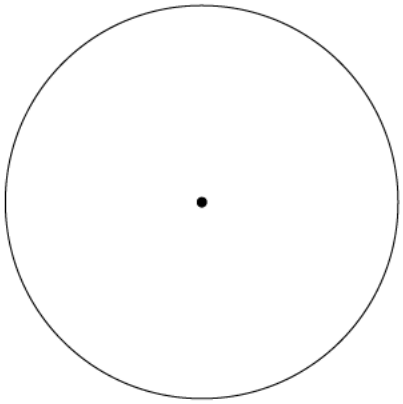

You may use this math worksheet as long as you help someone learn math. -> MATHX.NET <-

21)

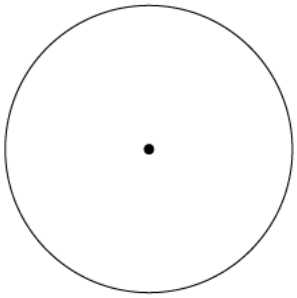

22)

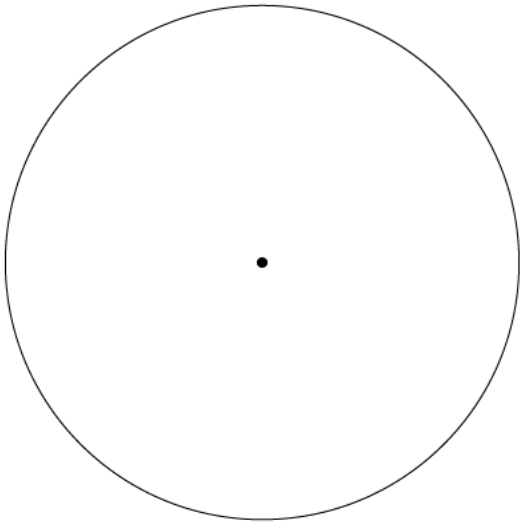

23)

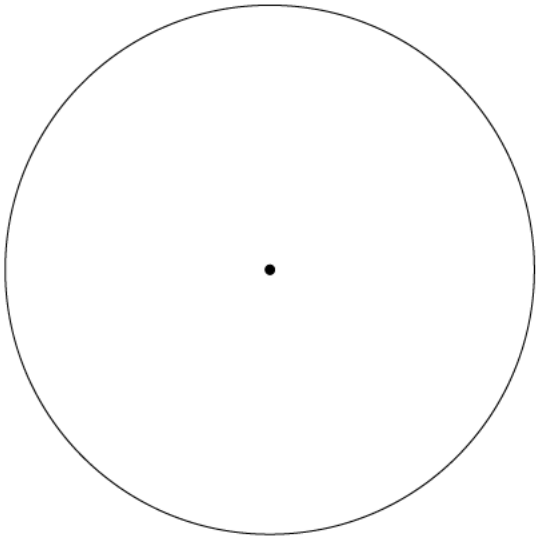

24)

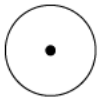

25)

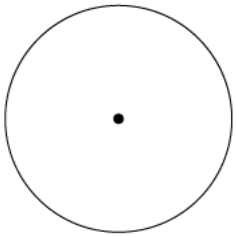

26)

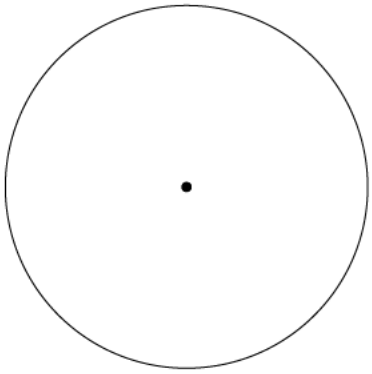

27)

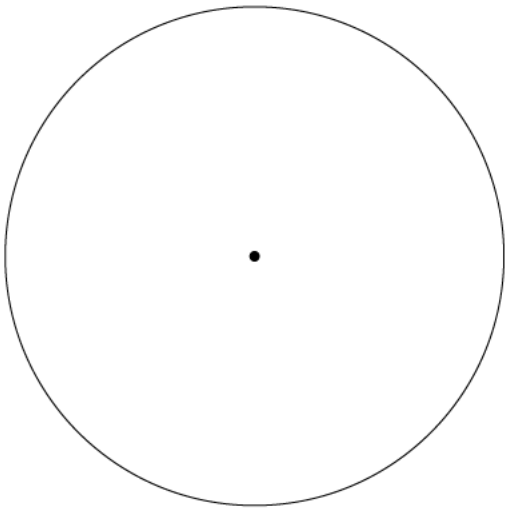

28)

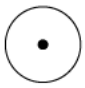

29)

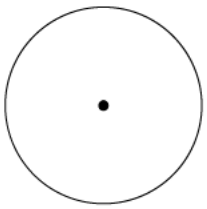

30)

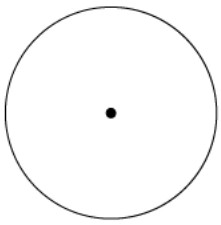

1) 12.6 cm	2) 17 cm	3) 13.2 cm	4) 17.6 cm
5) 22.6 cm	6) 18.2 cm	7) 23.2 cm	8) 18.8 cm
9) 4.4 cm	10) 23.9 cm	11) 5 cm	12) 24.5 cm
13) 5.7 cm	14) 10.1 cm	15) 10.7 cm	16) 6.3 cm
17) 6.9 cm	18) 11.3 cm	19) 15.7 cm	20) 16.3 cm
21) 11.9 cm	22) 21.4 cm	23) 22 cm	24) 3.8 cm
25) 9.4 cm	26) 15.1 cm	27) 20.7 cm	28) 3.1 cm
29) 8.2 cm	30) 8.8 cm		

You may use this math worksheet as long as you help someone learn math. -> MATHX.NET <-